Name _____

Video Practice Tools Games

Additional Practice 1-4
Understand Decimal Place Value

Another Look!

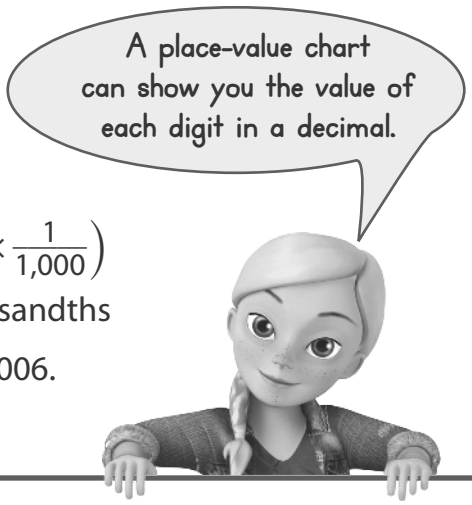

One of the largest ostrich eggs laid weighed 5.476 pounds. What is the value of the digit 6 in 5.476?

ones		tenths	hundredths	thousandths
5	.	4	7	6

Standard Form: 5.476

Expanded Form: $(5 \times 1) + \left(4 \times \frac{1}{10}\right) + \left(7 \times \frac{1}{100}\right) + \left(6 \times \frac{1}{1{,}000}\right)$

Number Name: Five and four hundred seventy-six thousandths

The digit 6 is in the thousandths place, so the value is 0.006.

1. Complete the place-value chart for the following number. Write its number name and tell the value of the underlined digit.

6.3<u>2</u>4

ones		tenths	hundredths	thousandths
	.			

2. Write 863.141 in expanded form.

In **3–5**, write each number in standard form.

3. $(8 \times 1) + \left(5 \times \frac{1}{100}\right) + \left(9 \times \frac{1}{1{,}000}\right)$

4. $1 + 0.9 + 0.08 + 0.001$

5. Four hundred twenty-five and fifty-two hundredths

In **6–9**, write two decimals that are equivalent to the given decimal.

6. 5.300 **7.** 3.7 **8.** 0.9 **9.** 2.50

10.

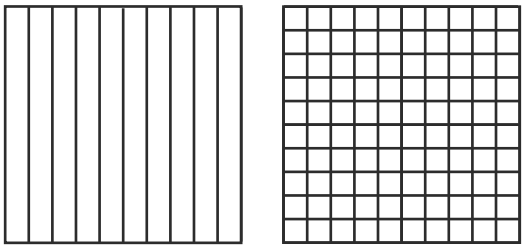

Shade the models to show that 0.7 and 0.70 are equivalent.

11. Marco has a piece of wood that measures $9 \times \frac{1}{10} + 6 \times \frac{1}{100} + 4 \times \frac{1}{1{,}000}$ meter. How can this measurement be written as a decimal?

12.

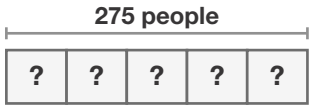

There are 275 people in the movie theater. The same number of people are seated in each of the 5 different sections of the theater. How many people are seated in each section?

13. **Construct Arguments** Cheryl's softball batting average is 0.340, and Karin's is 0.304. Karin says they have the same average. What error did she make? Explain.

14. **Number Sense** Nico spent eight dollars and seventy-five cents on lunch. Which two items did Nico buy?

DATA

Lunch Menu

Item	Price
Hamburger	$4.20
Chef Salad	$4.50
Tuna Sandwich	$4.05
Pizza	$4.25

15.

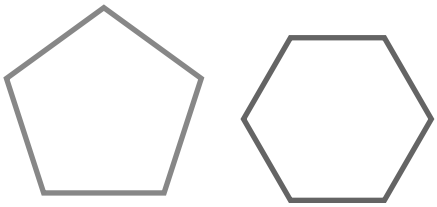

Higher Order Thinking Anthony drew a pentagon with each side measuring 6 inches. Carol drew a hexagon with each side measuring 5 inches. Which shape has a greater perimeter? Write an equation to help explain your answer.

Assessment Practice

16. Find two decimals that are equivalent to $(8 \times 100) + \left(3 \times \frac{1}{10}\right) + \left(6 \times \frac{1}{100}\right)$. Write the decimals in the box.

8.36 800.36 800.036 800.306 8.360 800.360

© by Savvas Learning Company LLC. 5